CUADRILÁTEROS

ESTUDIA

Clasificación de los cuadriláteros.

PARALELOGRAMOS: son los que tienen los lados paralelos dos a dos.
*Rectángulo- tiene 4 ángulos rectos.
*Rombo- los 4 lados miden igual. Sus ángulos no son rectos.
*Cuadrado- los 4 lados miden lo mismo y sus ángulos son rectos.

NO PARALELOGRAMOS
*Trapecio- tiene dos lados paralelos y los otros dos no son paralelos.
*Trapezoide- no tiene ningún lado paralelo.

Escribe el nombre de estos cuadriláteros.

1.

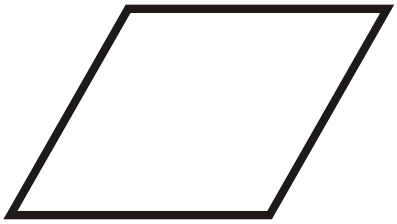

2.

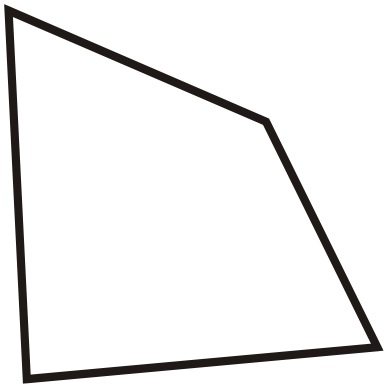

3.

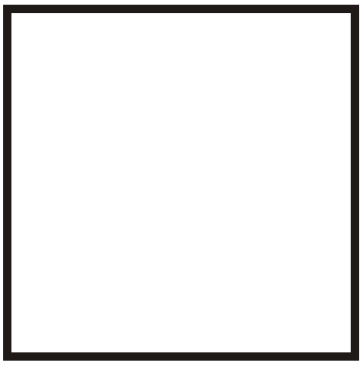

4.

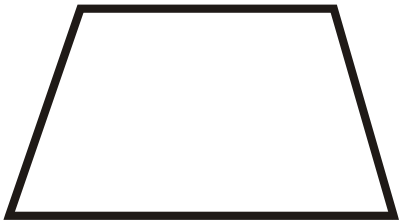

Escribe el nombre de estos polígonos.

Obj. Los polígonos. Cuadriláteros

5.

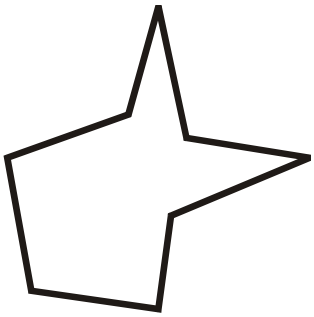

6.

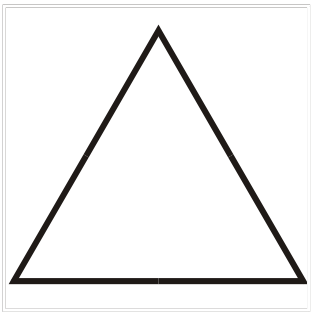

7.

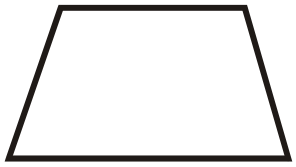

8.

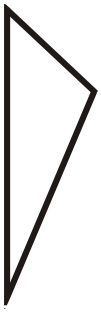

9.

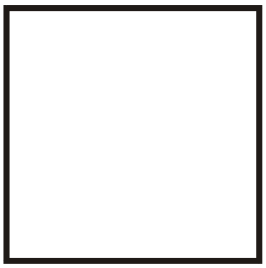

10.

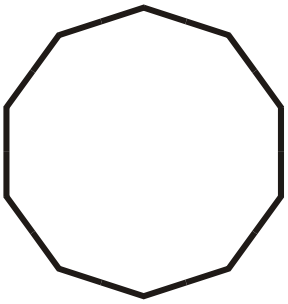

11.

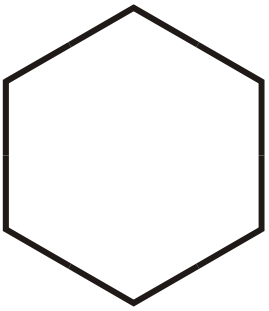

12.

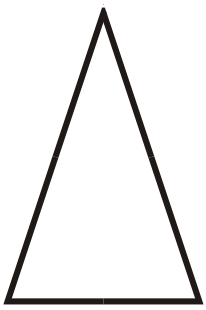

13.

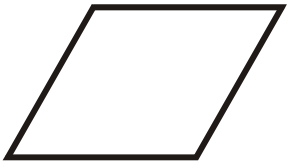

14.

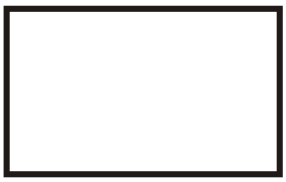

15.

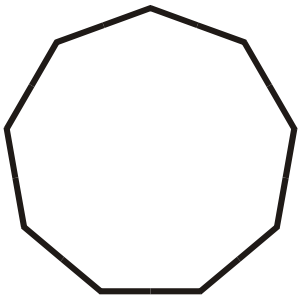

16.

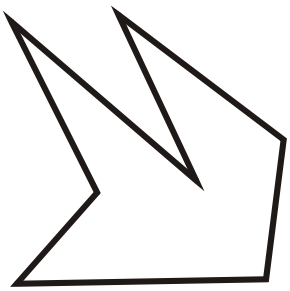

Escribe el nombre de estos polígonos.

Obj. Los polígonos. Cuadriláteros

17.

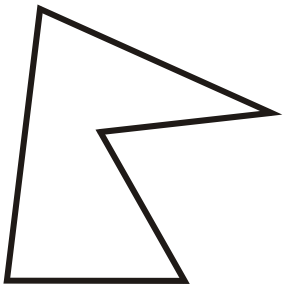

18.

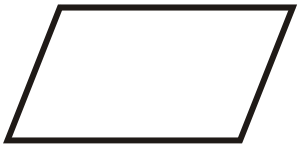

19.

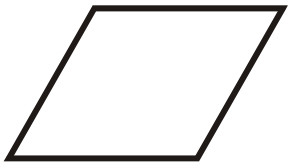

20.

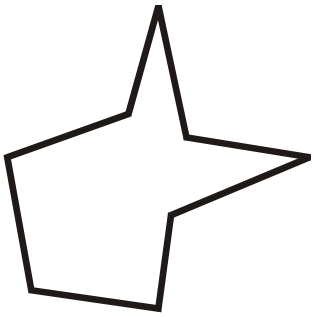

21.

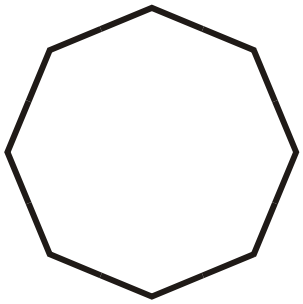

22.

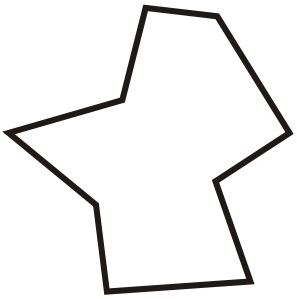

23.

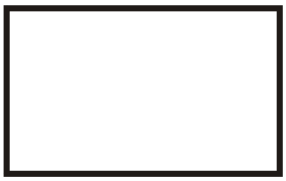

24.

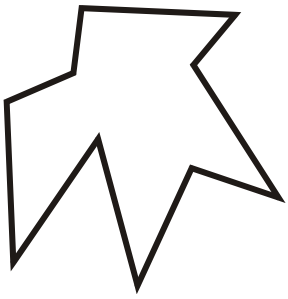

25.

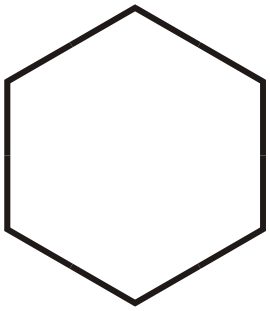

26.

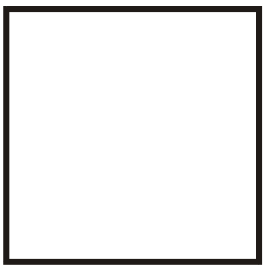

27.

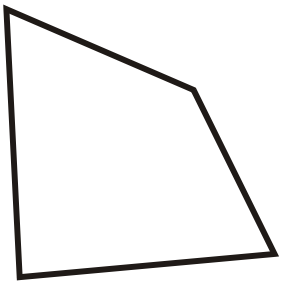

28.

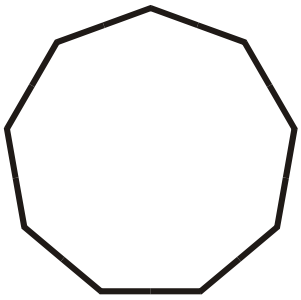

Escribe el nombre de estos polígonos.

Obj. Los polígonos. Cuadriláteros

29.

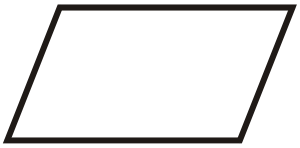

30.

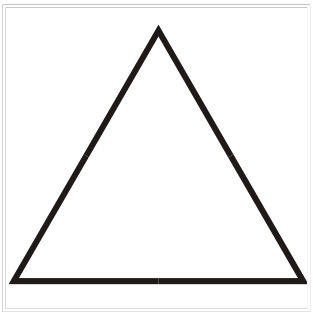

31.

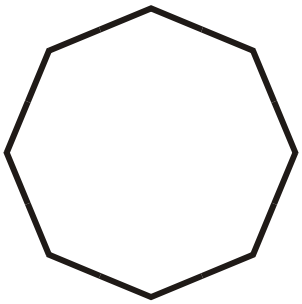

32.

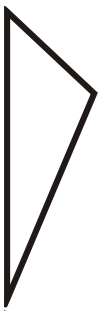

33.

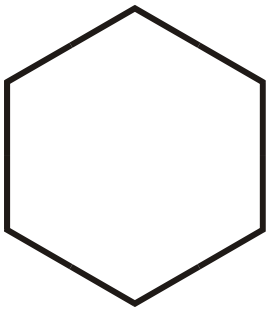

34.

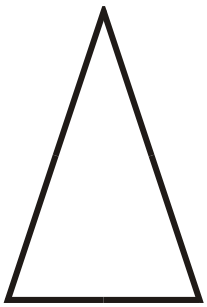

35.

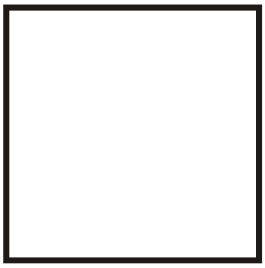

36.

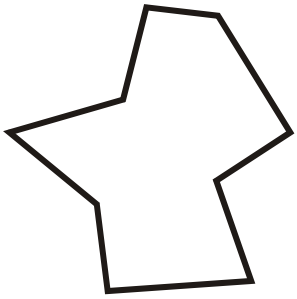

37.

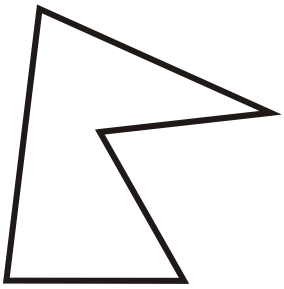

38.

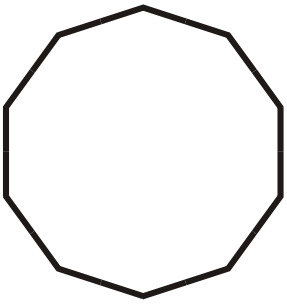

39.

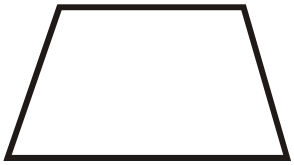

40.

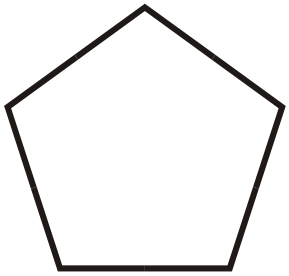

Escribe el nombre de estos polígonos.

Obj. Los polígonos. Cuadriláteros

41.

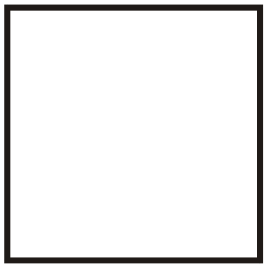

42.

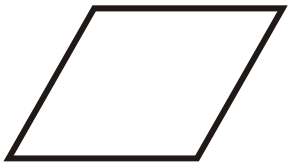

43.

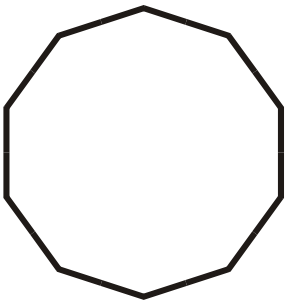

44.

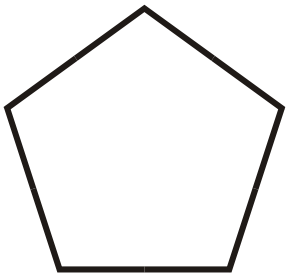

45.

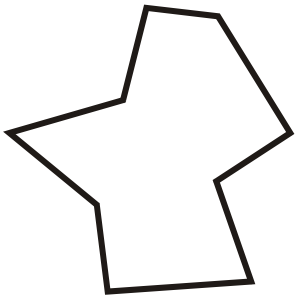

46.

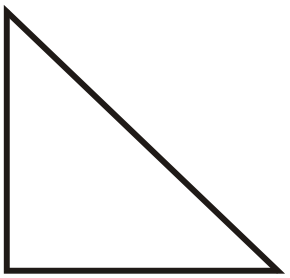

47.

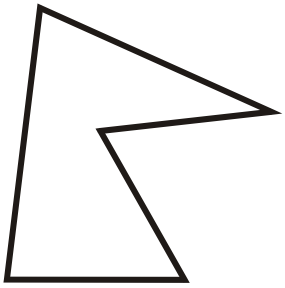

48.

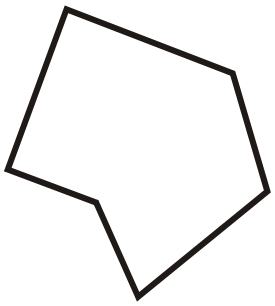

49.

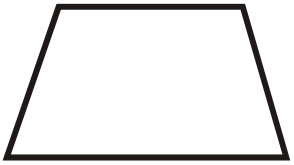

50.

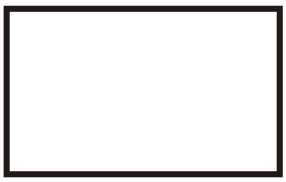

51.

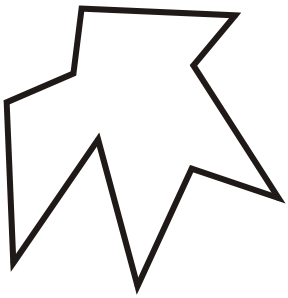

52.

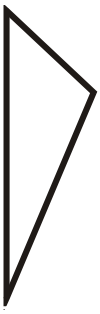

Escribe el nombre de estos polígonos.

Obj. Los polígonos. Cuadriláteros

53.

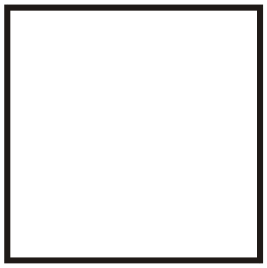

54.

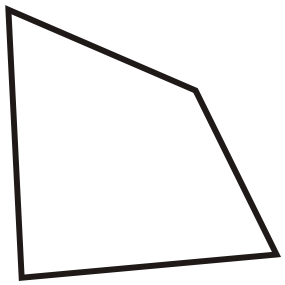

55.

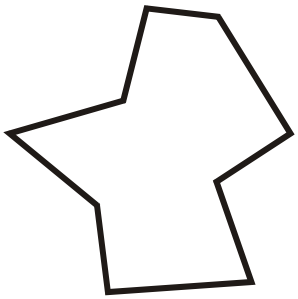

56.

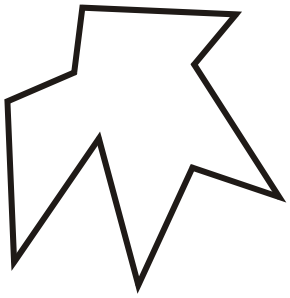

57.

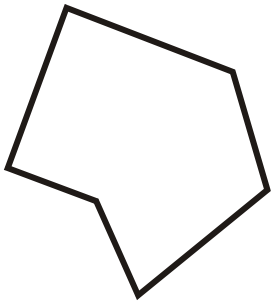

58.

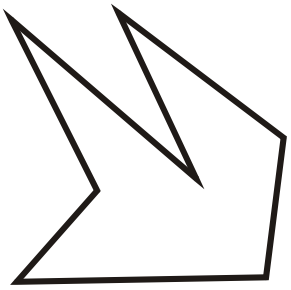

59.

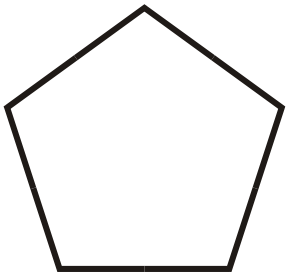

60.

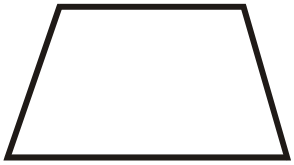

61.

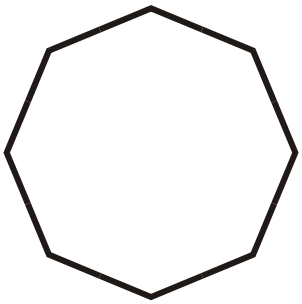

62.

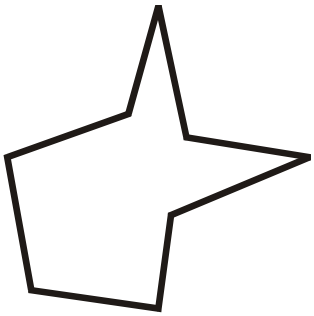

63.

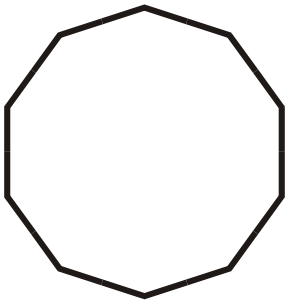

64.

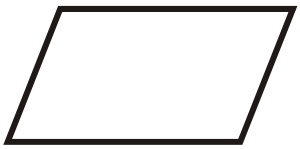

Escribe el nombre de estos polígonos.

Obj. Los polígonos. Cuadriláteros

65.

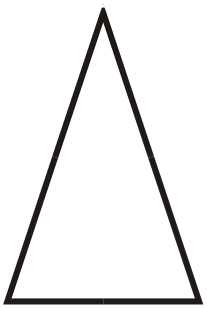

66.

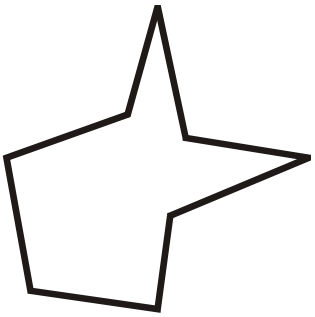

67.

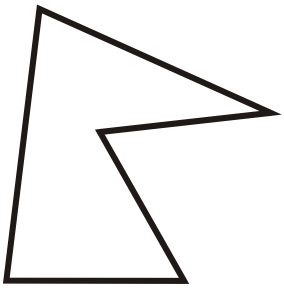

68.

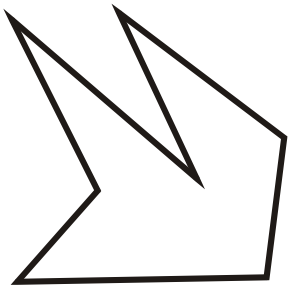

69.

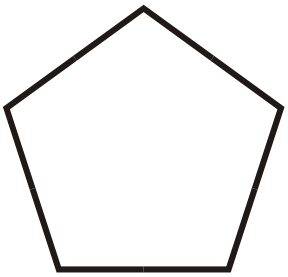

70.

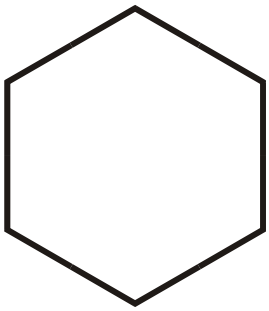

71.

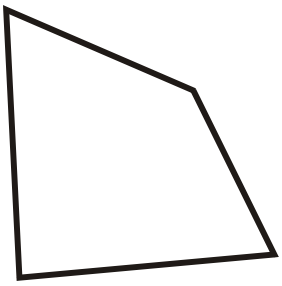

72.

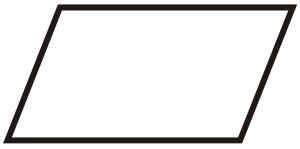

73.

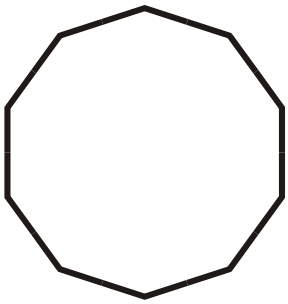

74.

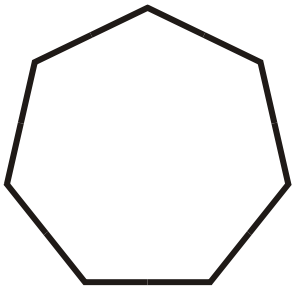

75.

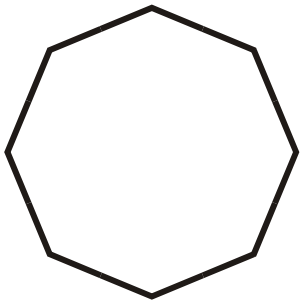

76.

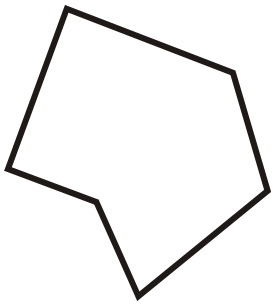